Name……. Class……. Date……

Write down the times shown on these clocks.

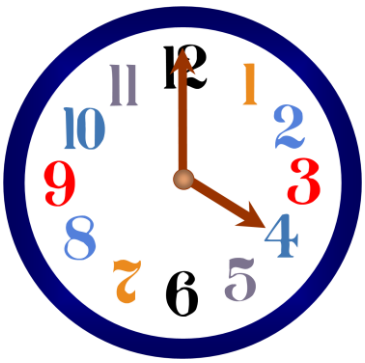	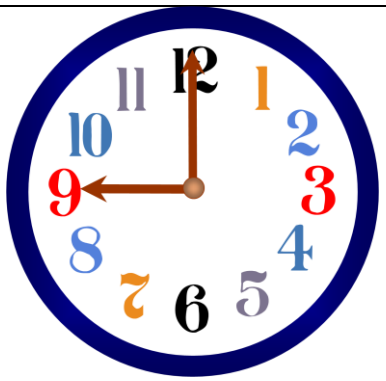	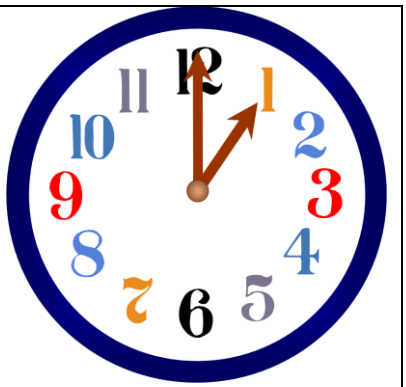
4 o’clock		
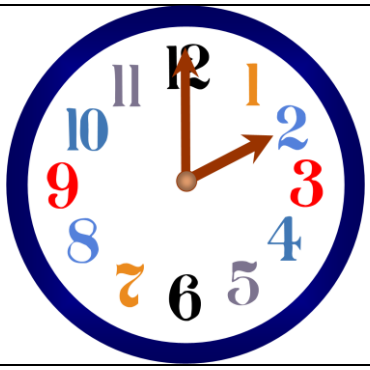	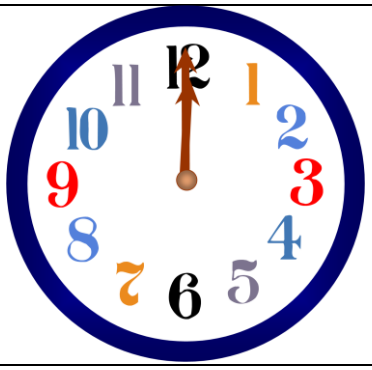	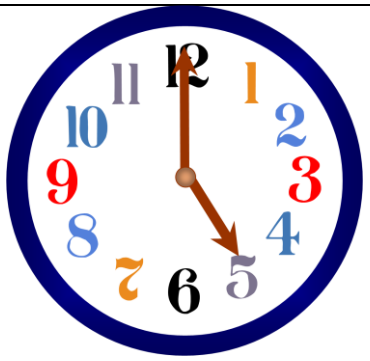
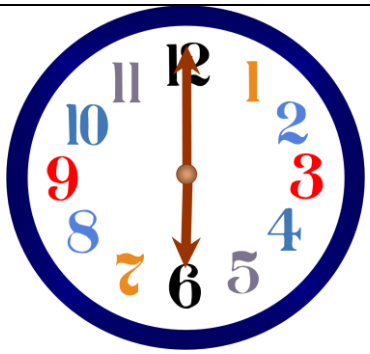	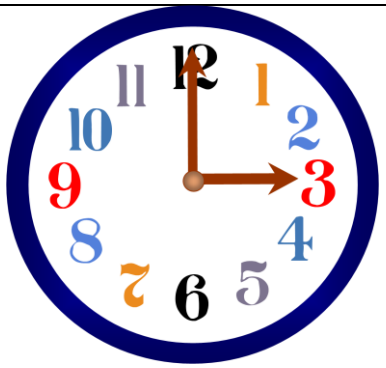	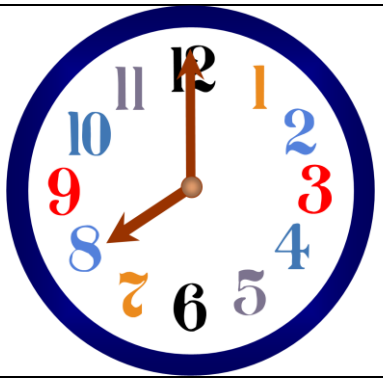

Name……. Class……. Date……

Write down the times shown on these clocks.

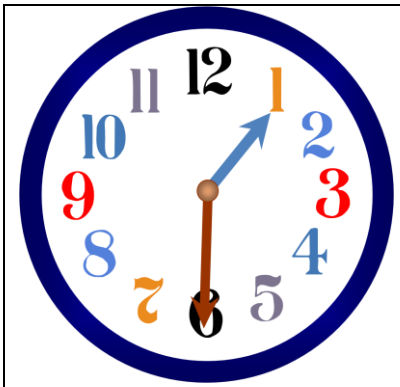	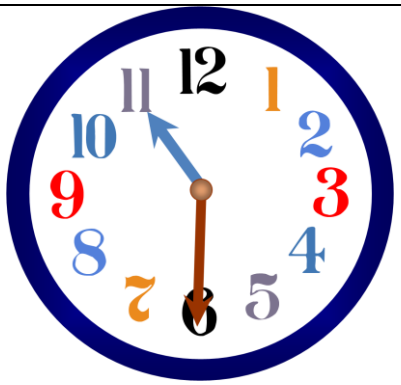	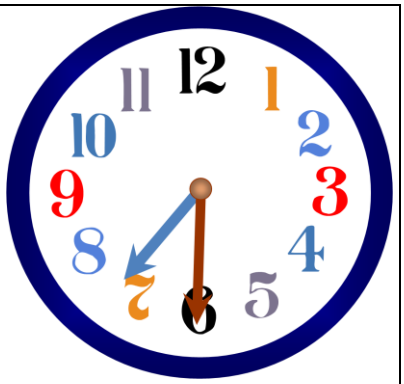
Half past 1		
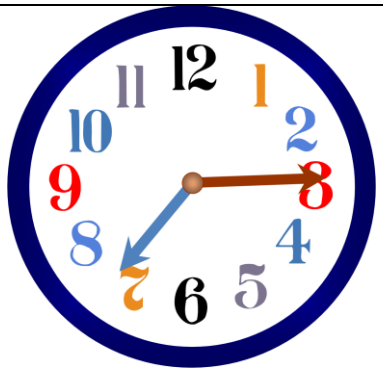	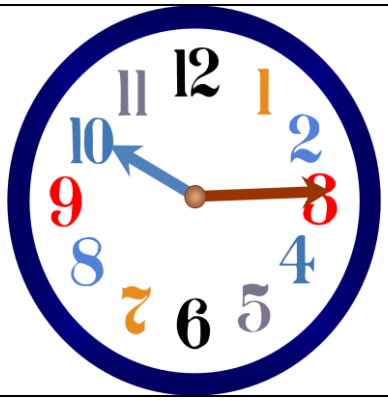	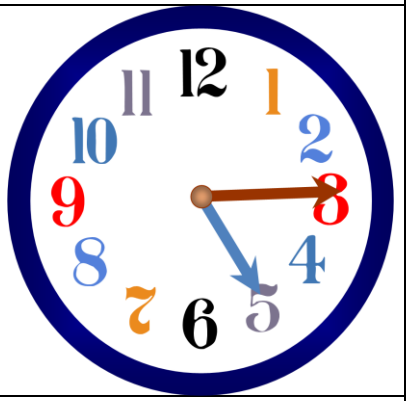
Quarter past 7		
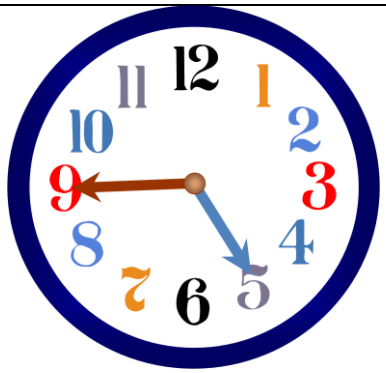	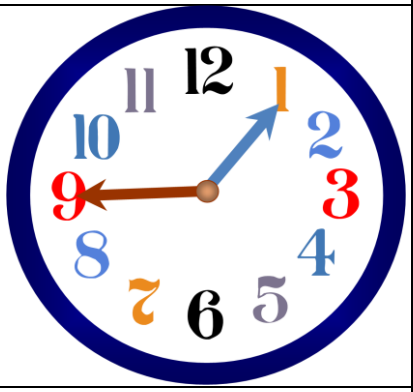	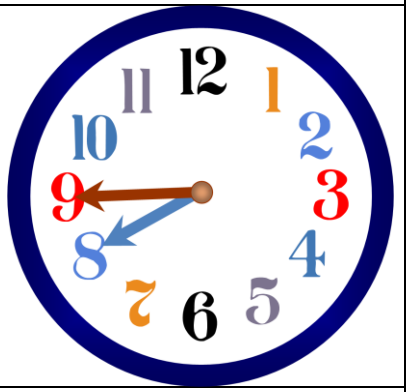
		Quarter to 8