# Line of Symmetry

1.

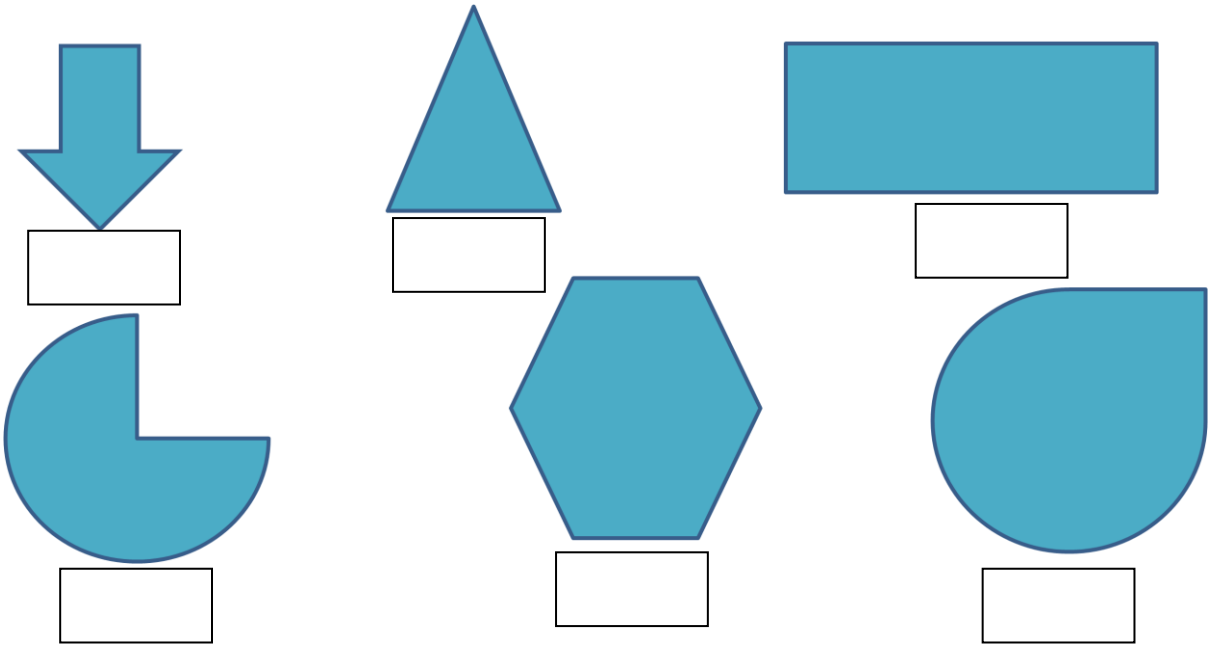

Write below each shape how many lines of symmetry it has:

2.

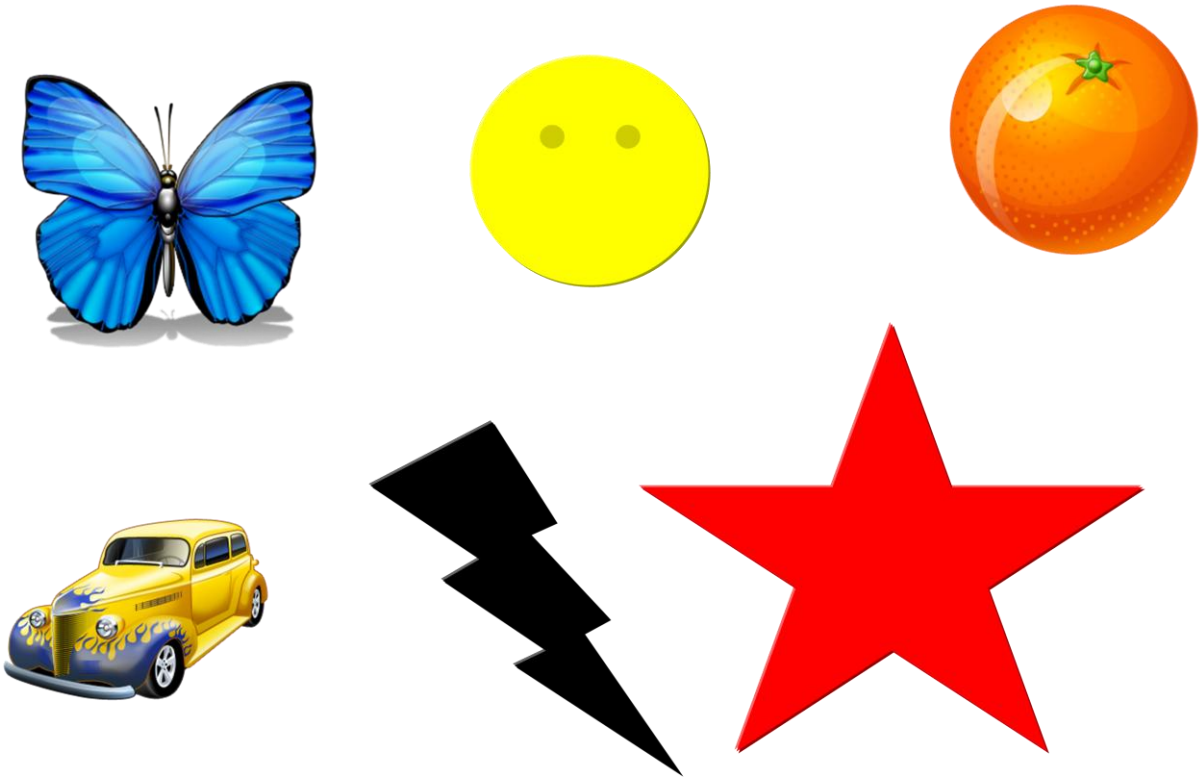

Circle the objects which are symmetrical

# Line of Symmetry

3.

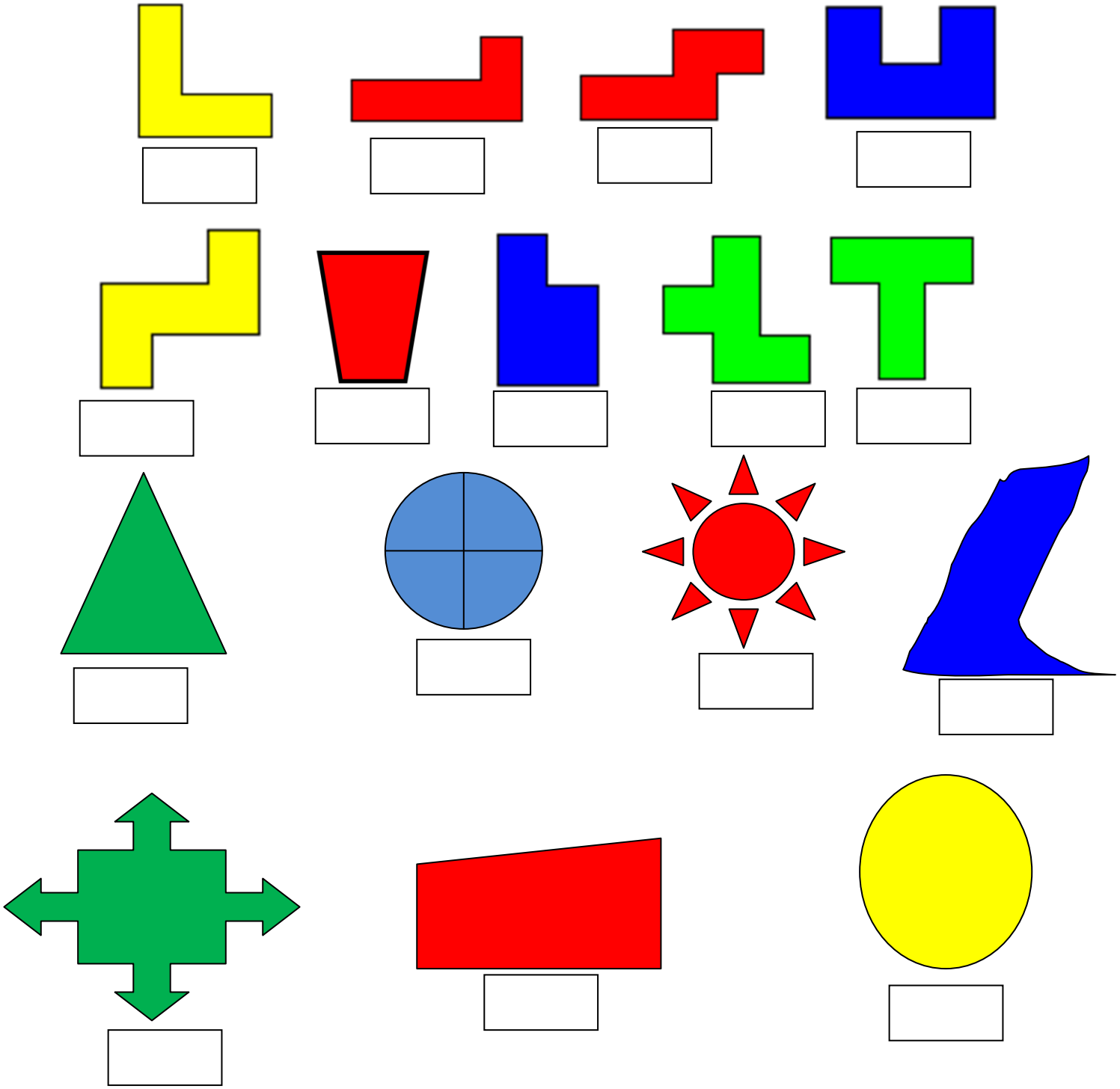

Draw the lines of symmetry, if any on each of these shapes. Write down how many lines of symmetry each shape has in each box.