Name:..... Areas of Rectangles

Fill in the missing details in the table. Note that diagrams are not drawn to scale.

Rectangle	Length	Width	Area
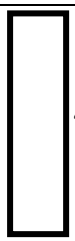 4cm		4cm	$8cm^2$
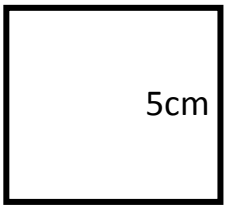 5cm			$25cm^2$
6cm 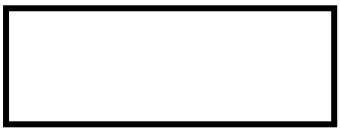			$12cm^2$
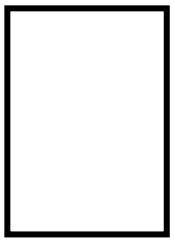 9cm			$63cm^2$
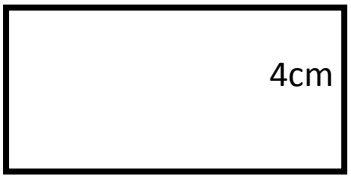 4cm	8cm		
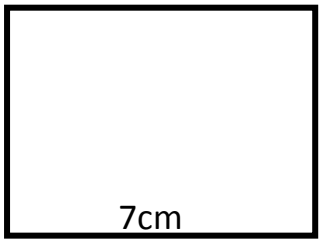 7cm			$35cm^2$

Name:..... Areas of Triangles

Fill in the missing details in the table. Note that diagrams are not drawn to scale.

Triangle	Base	Height	Area
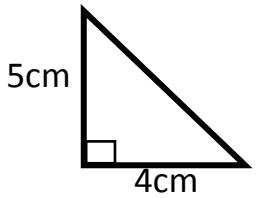		5cm	
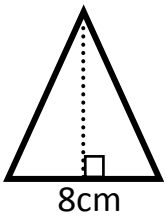			$16cm^2$
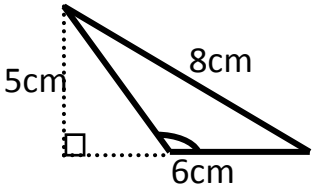	6cm		
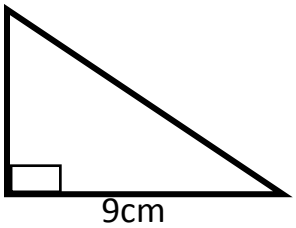			$27cm^2$
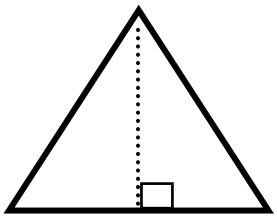			$15cm^2$
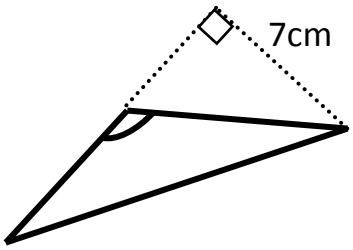	7cm		$35cm^2$

Name:.....

Areas of Parallelograms

Fill in the missing details in the table. Note that diagrams are not drawn to scale.

Parallelogram	Base	Height	Area
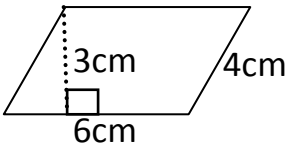	6cm		
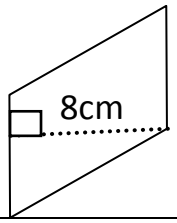			$96cm^2$
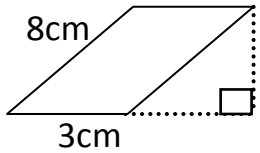	3cm		$9cm^2$
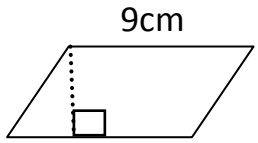		7cm	